Compter avec les pingouins

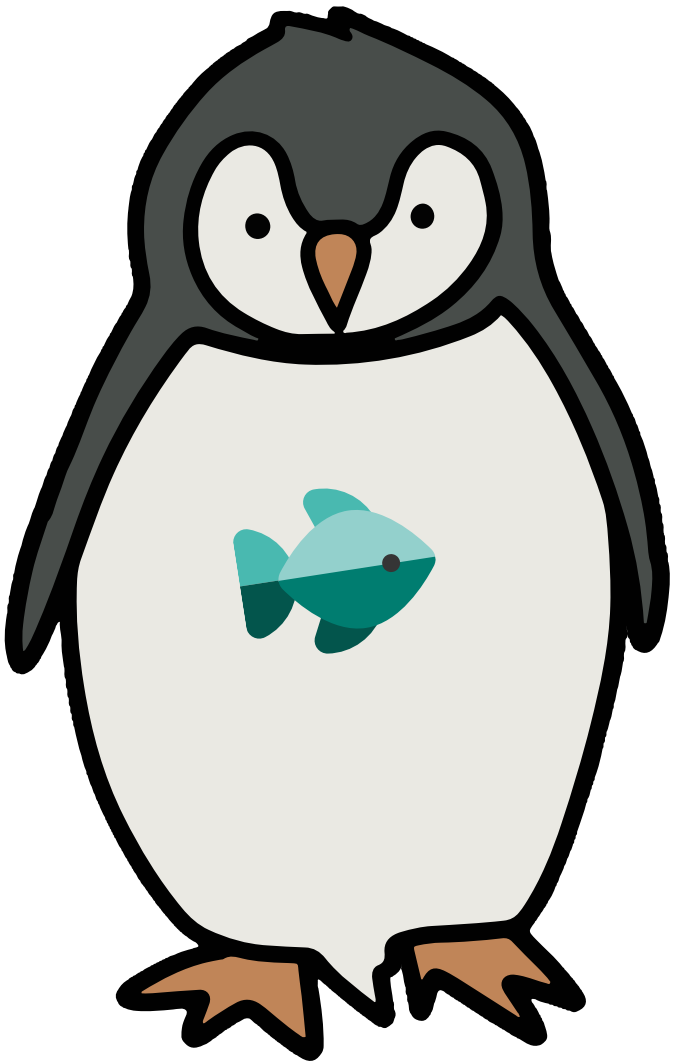

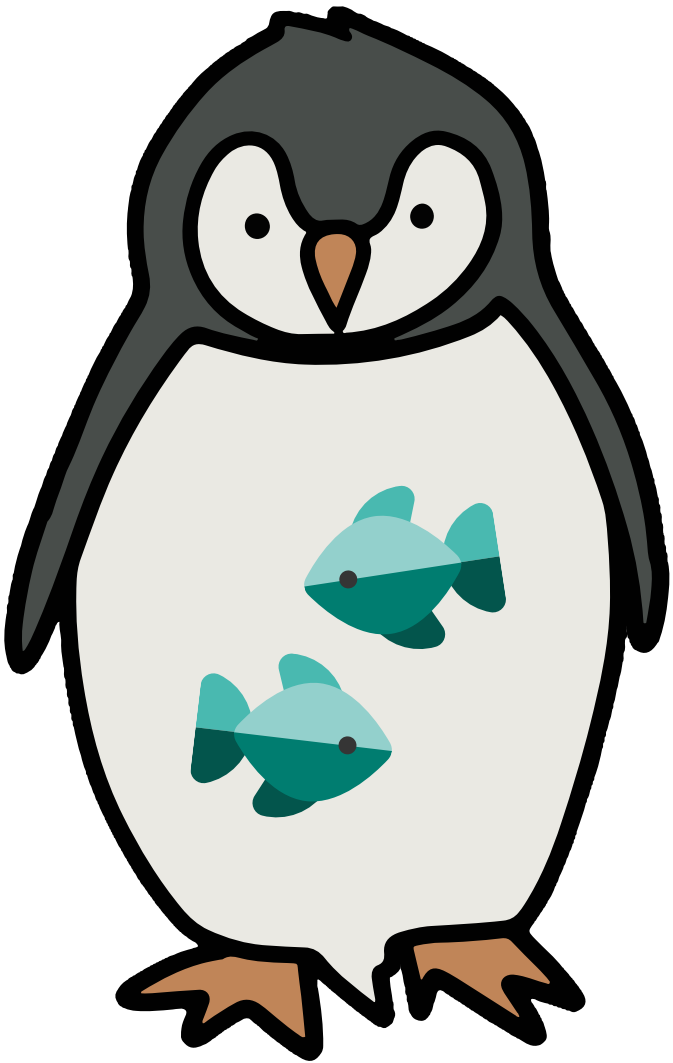

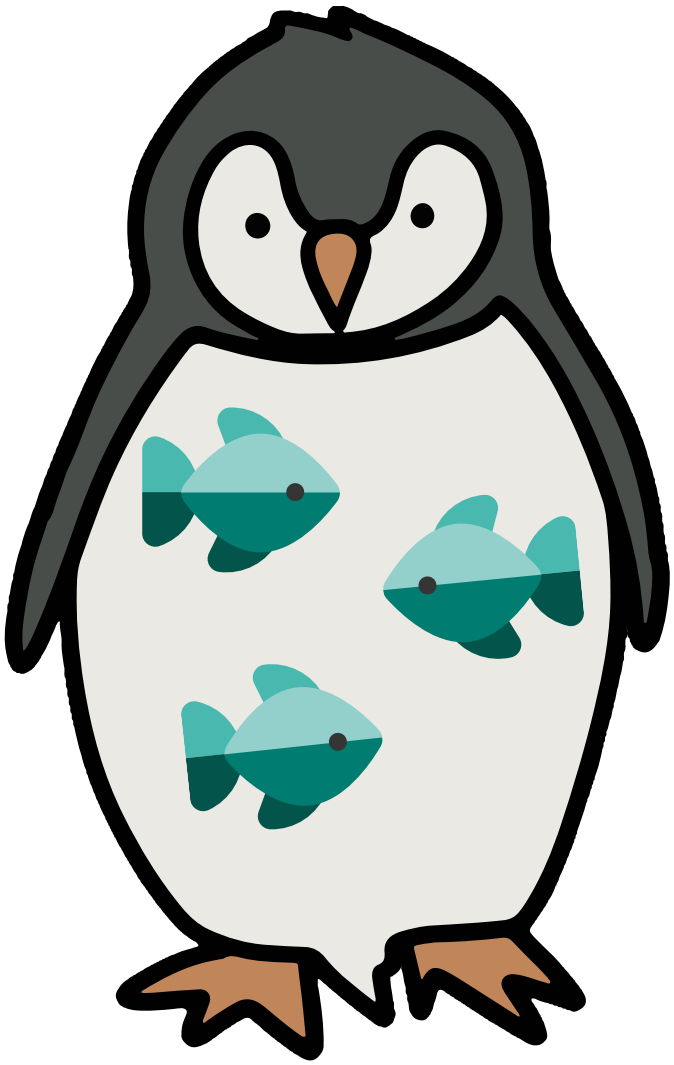

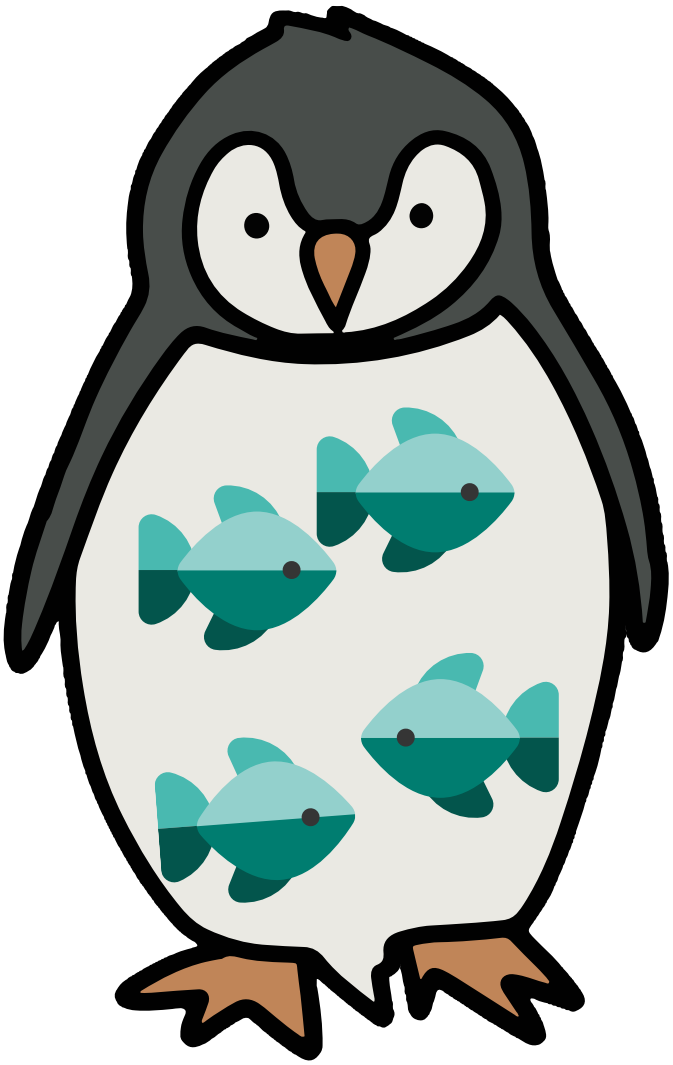

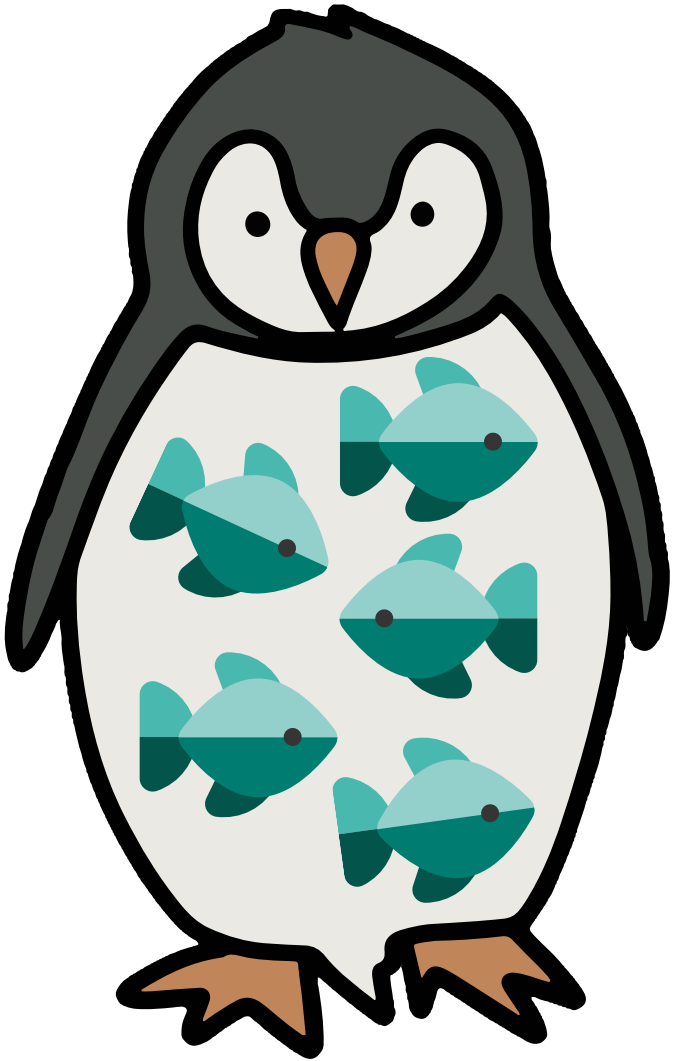

Jeu n°1
Il faut compter combien de poissons à manger chaque pingouin et mettre dessous la bonne carte chiffre.

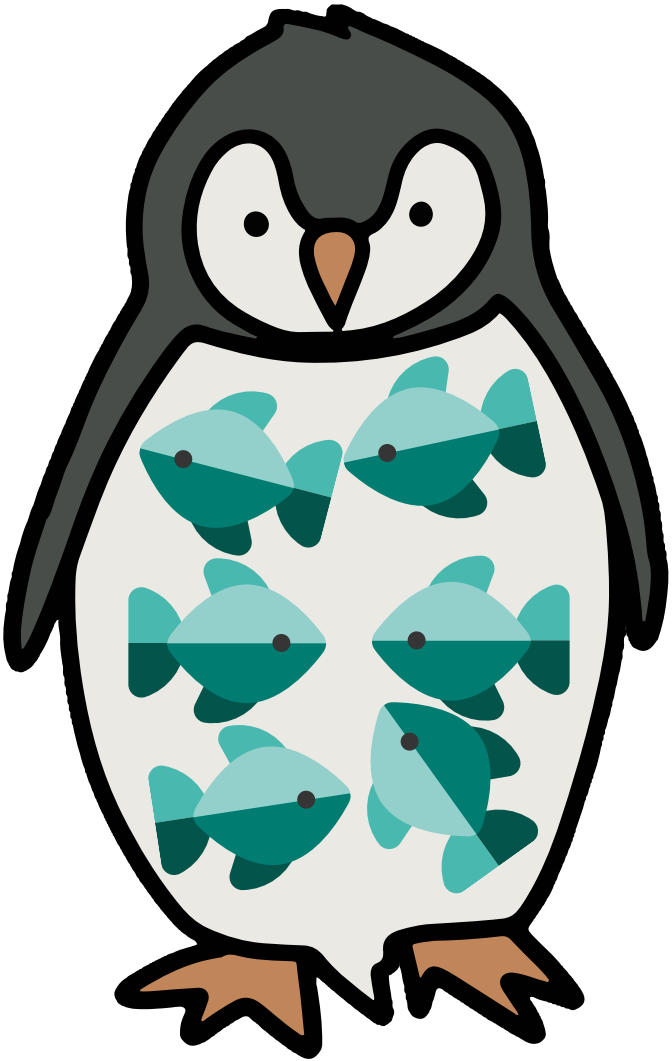

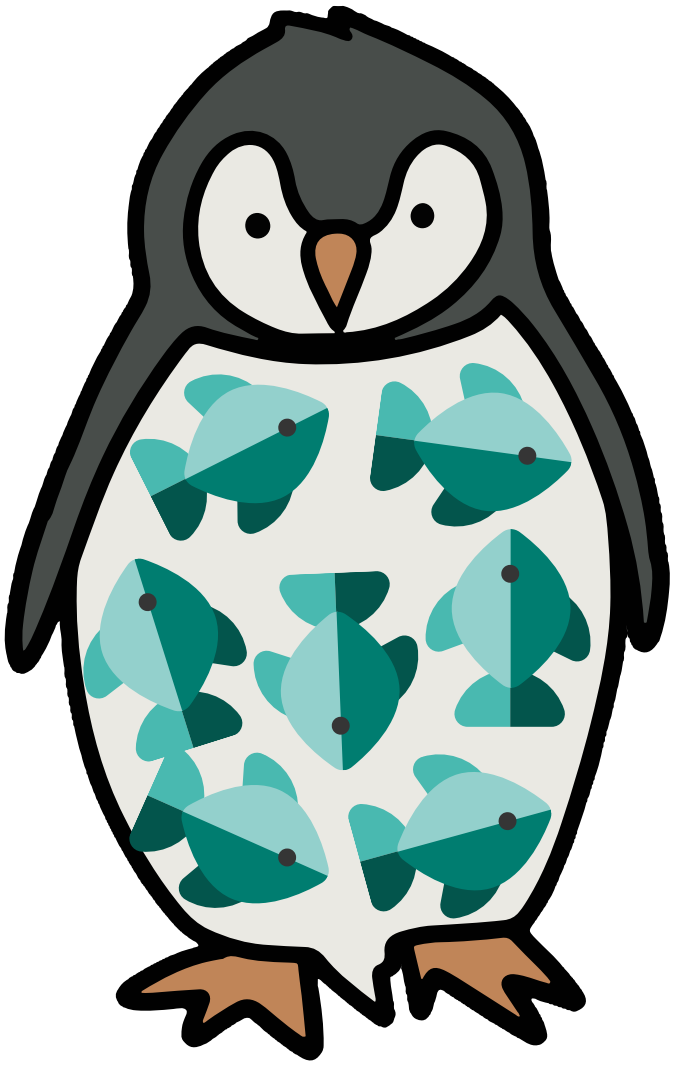

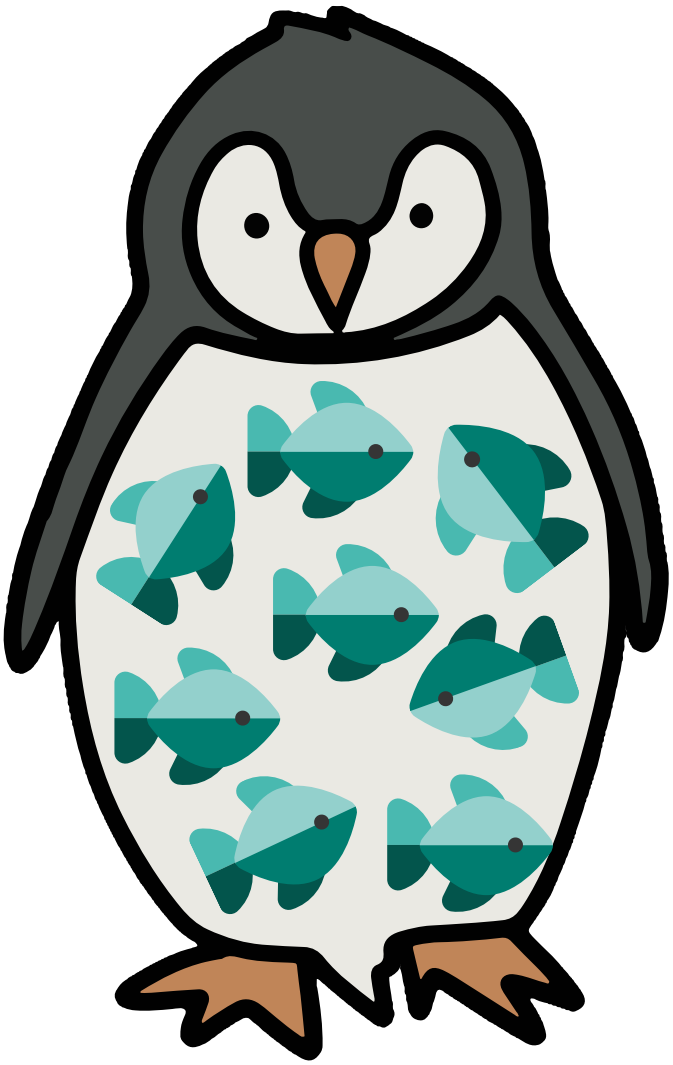

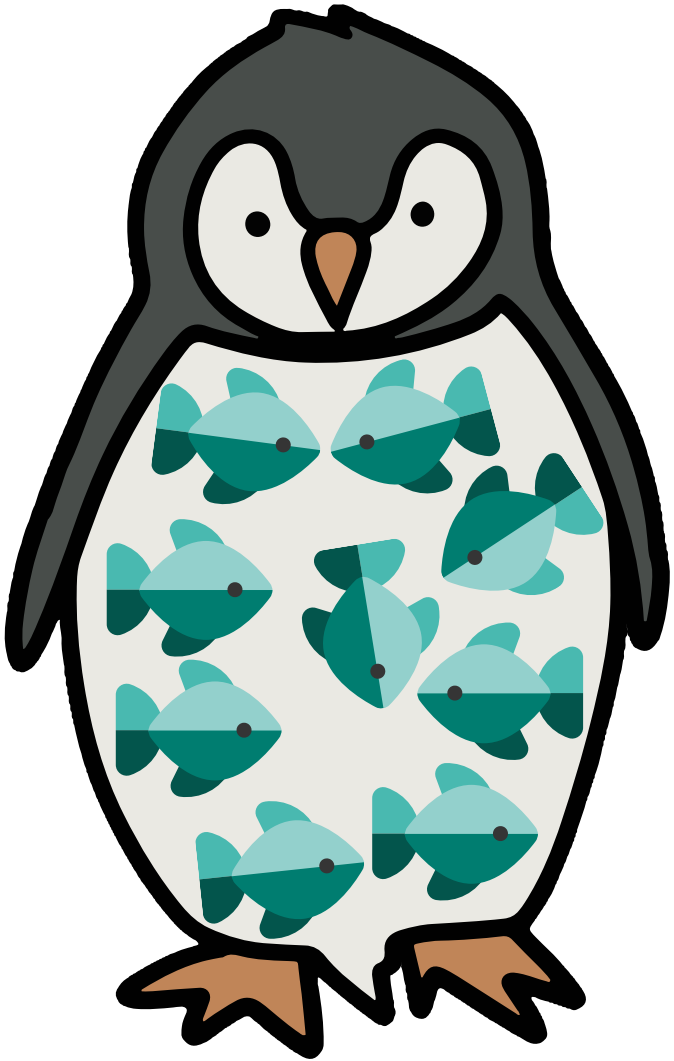

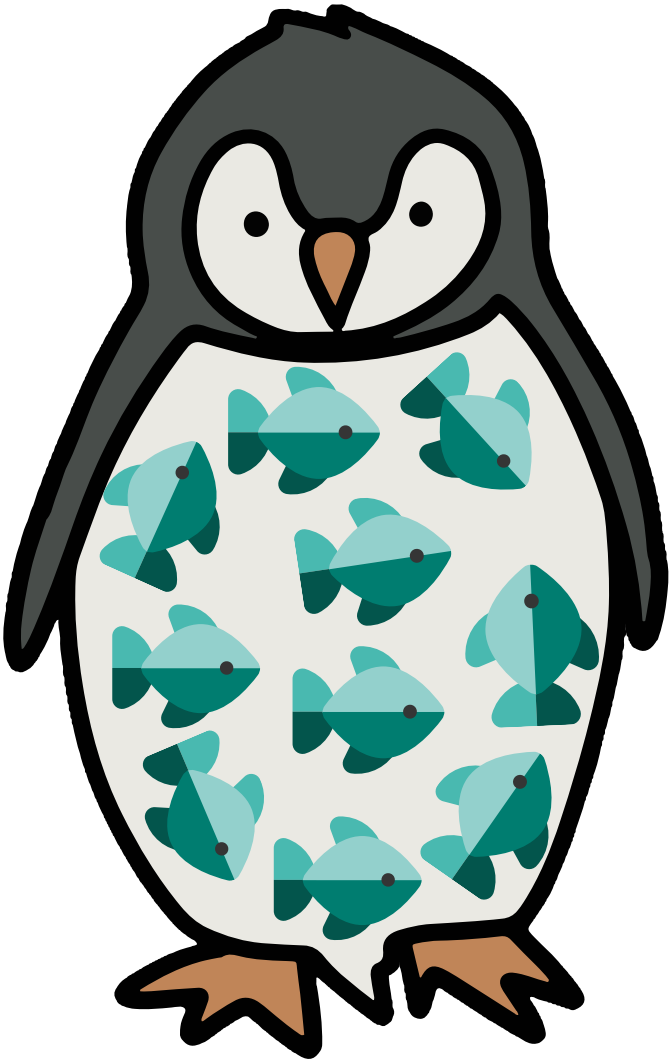

Jeu n°2
Cette fois, il faut donner au pingouin le nombre de poissons qu'il réclame.

Ce fichier est la propriété intellectuelle de 123 petites graines.
Usage commercial interdit !
www.123petitesgraines.fr

1

2

3

4

5

6

7

8

9

10

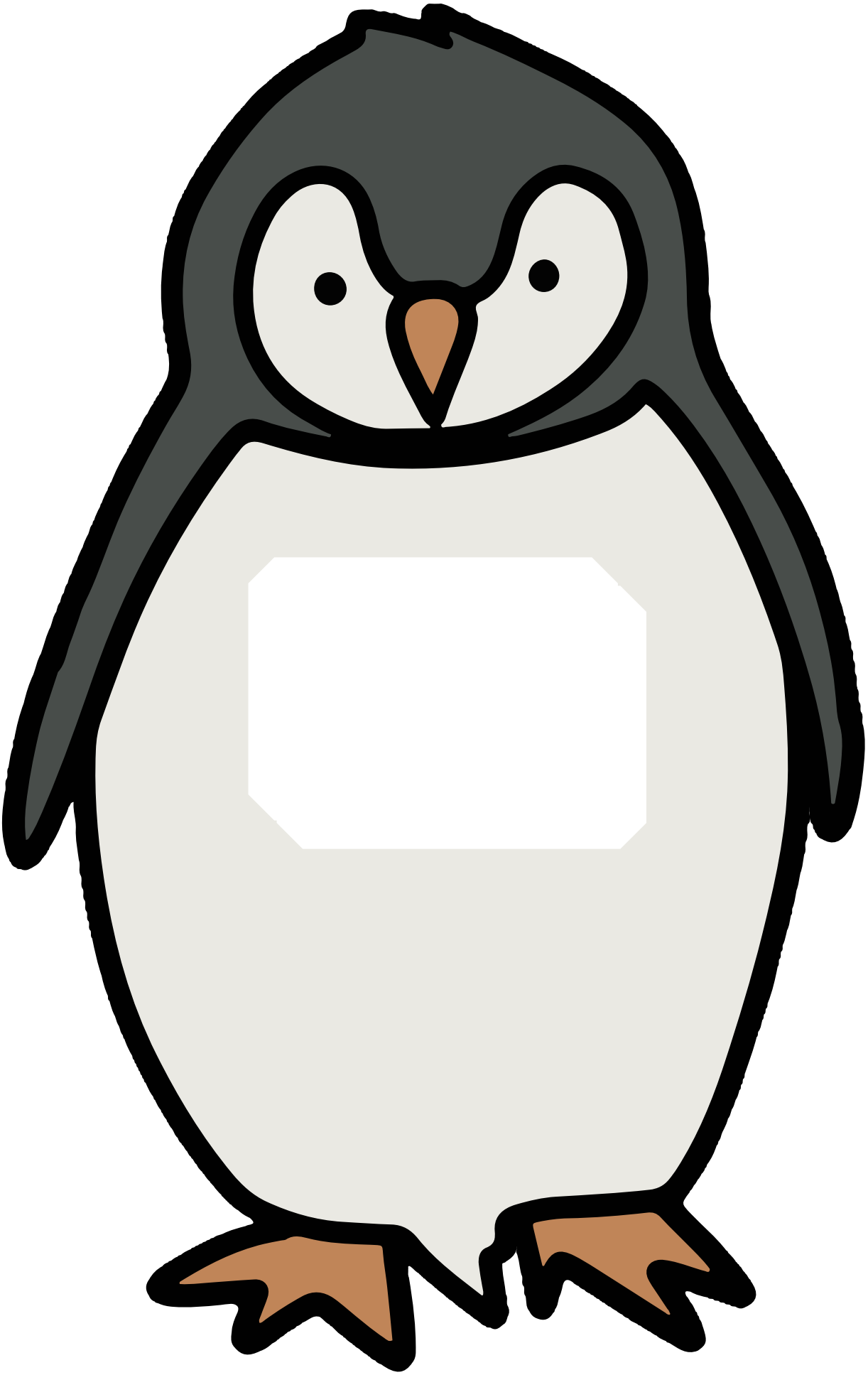

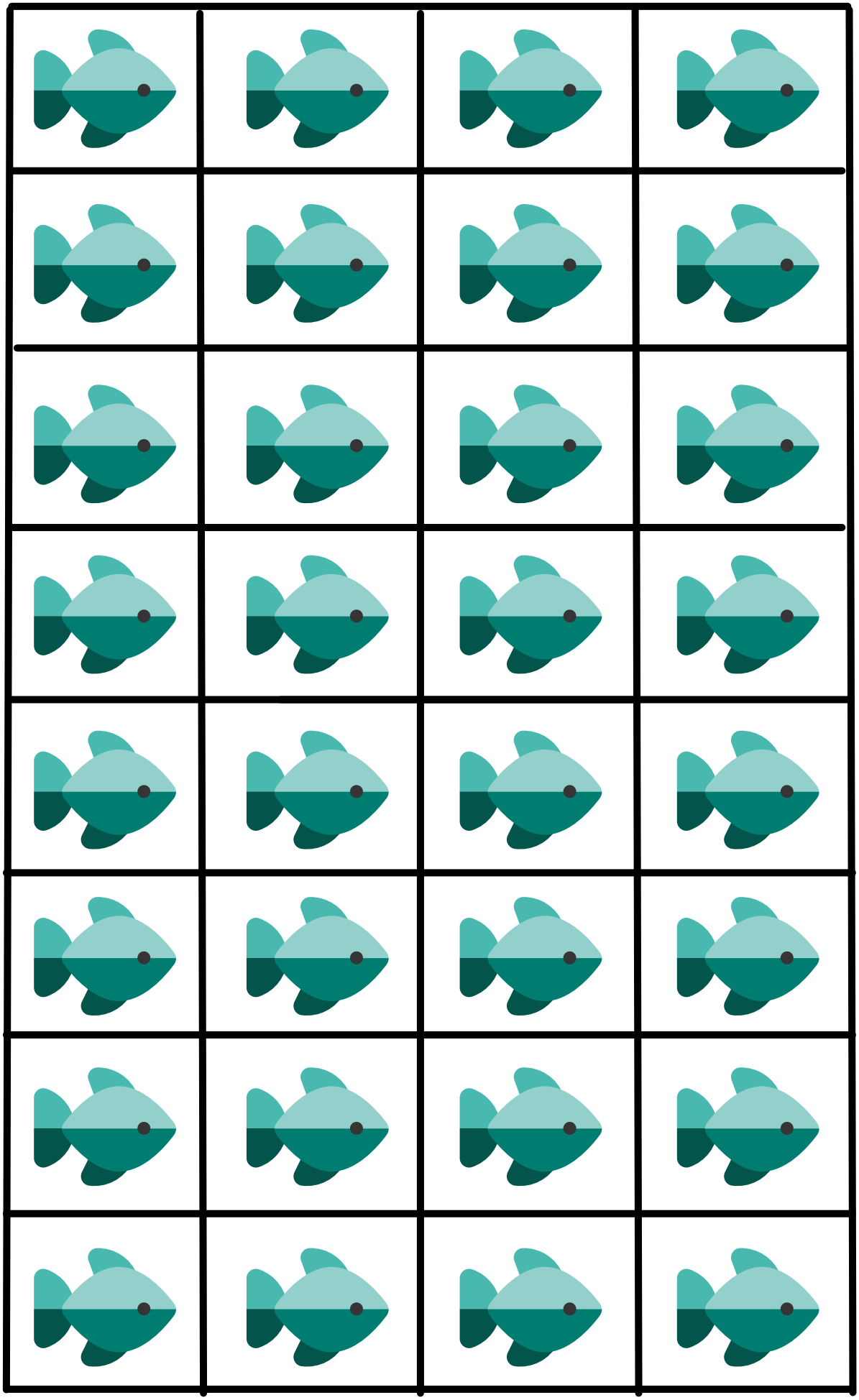

1

2

3

4

5

6

7

8

9

10